Homework Name_____

Weathering and Mass Wasting

1. What is the difference between mechanical weathering and chemical weathering?

2. List the factors that control the rate of weathering of a rock:

3.

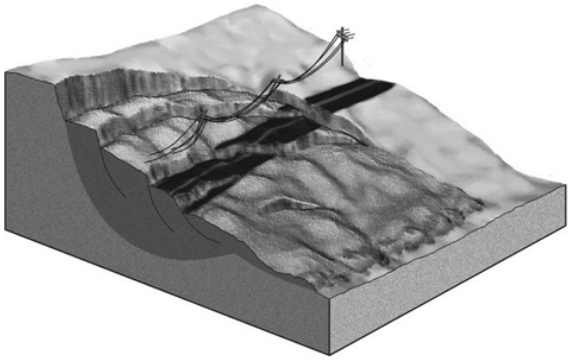

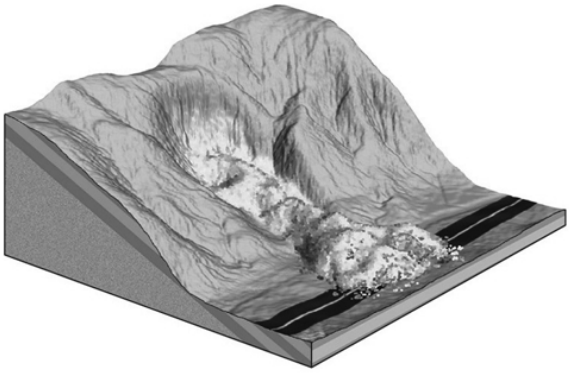

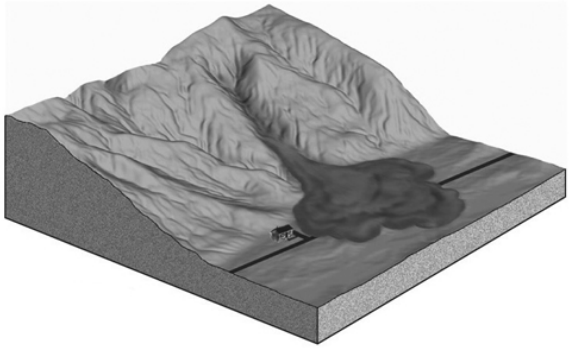

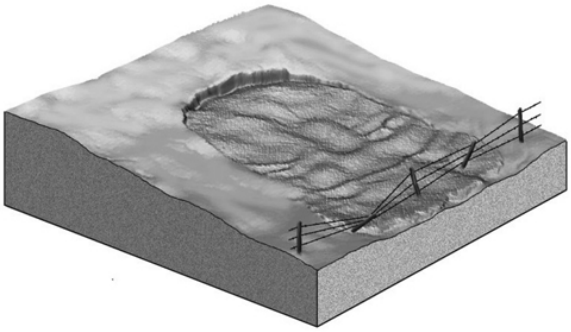

For each diagram below, explain the type of mass wasting being illustrated:

4. Write definitions for the following terms:
   a. eluviation
   b. frost wedging
   c. lahar
   d. leaching
   e. talus slope